Solve Sumerian Math Equations

Name _____

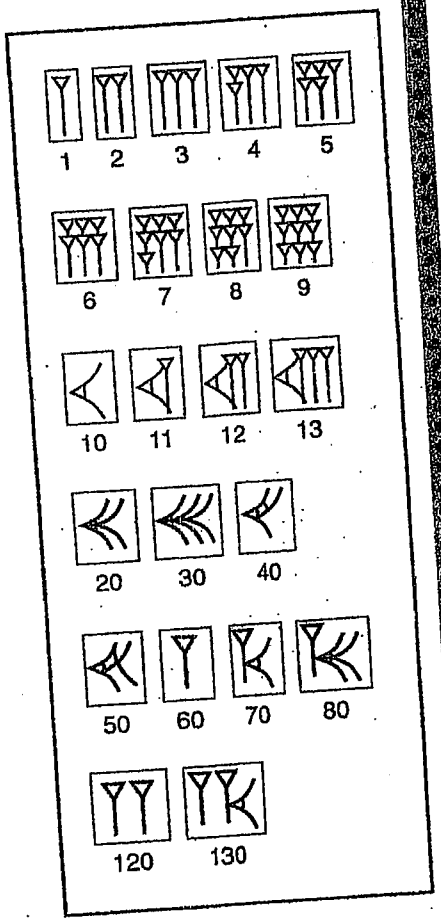

Solve the following mathematical equations using the Sumerian number system. Place the number under each Sumerian symbol on the line provided. Refer to the chart to help you decipher the symbols.

A. 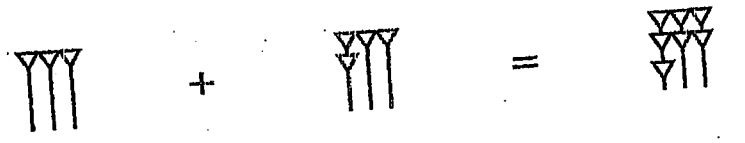

_____ + _____ = _____

B. 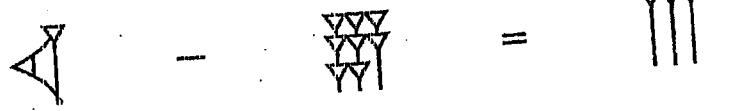

_____ − _____ = _____

C. 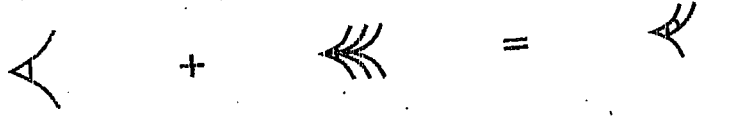

_____ + _____ = _____

D. 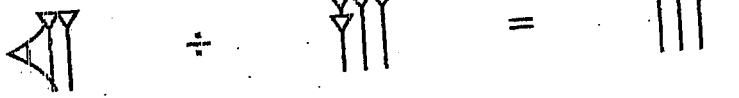

_____ ÷ _____ = _____

E. 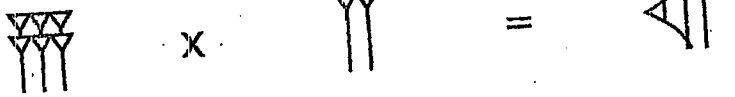

_____ × _____ = _____

F. 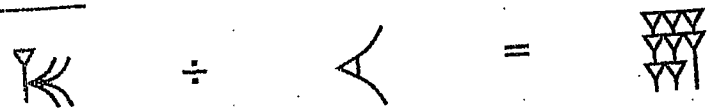

_____ ÷ _____ = _____

G. 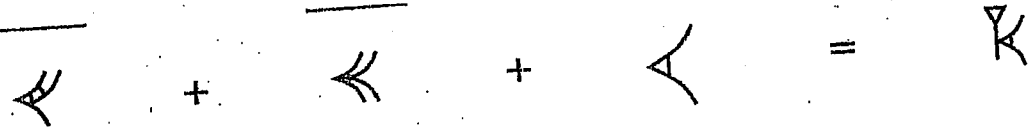

_____ + _____ + _____ = _____

H. 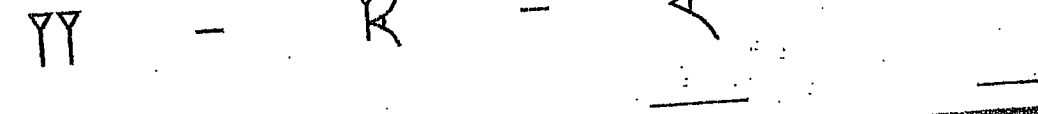

_____ − _____ − _____ = _____